MINISTRY OF EDUCATION
PRIMARY ENGAGEMENT PROGRAMME
GRADE ONE WORKSHEET
SUBJECT: MATHEMATICS
LESSON: 3 WEEK 1
TOPIC: Number Concepts

Name: _____ Date: _____

PRACTICE EXAMPLE: Trace the numerals below

Trace the following numerals listed below

11	11	11	11	11
12	12	12	12	12
13	13	13	13	13
14	14	14	14	14
15	15	15	15	15

ON YOUR OWN

1.

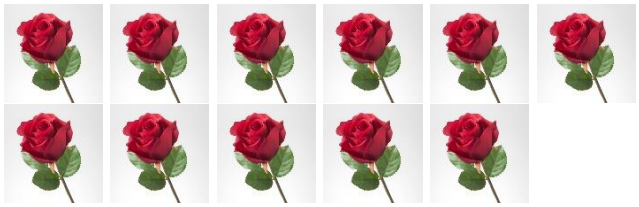

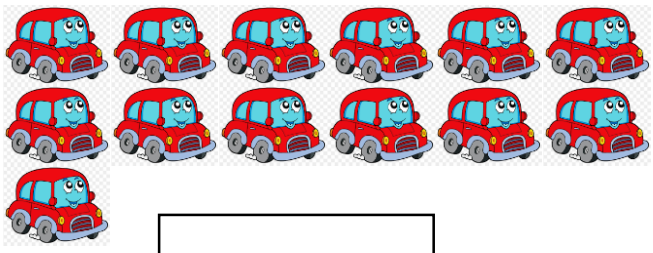

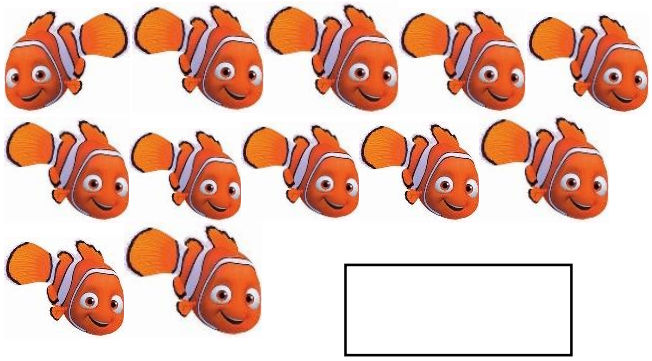

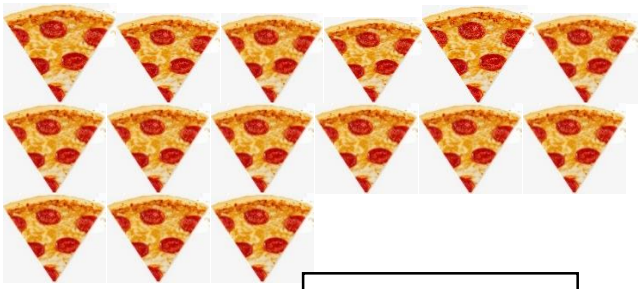

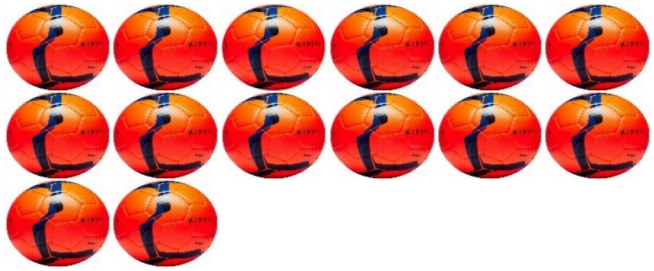

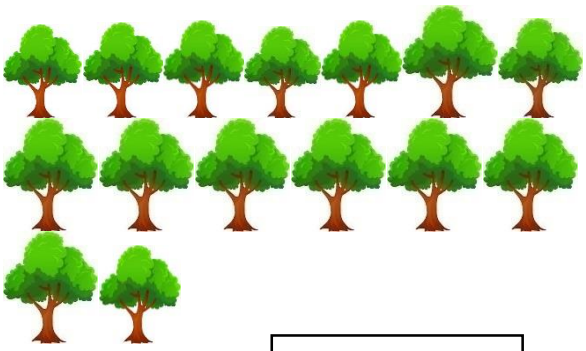

Count then write the correct number in the box for each group of items.

2. Match the following numbers to their correct names.

Number Names	Numerals
eleven	16
twelve	19
thirteen	14
fourteen	20
fifteen	18
sixteen	12
seventeen	15
eighteen	13
nineteen	17
twenty	11